Name _____ Date _____

Lesson 8.2 Extra Practice

Find the area of the figure.

1.

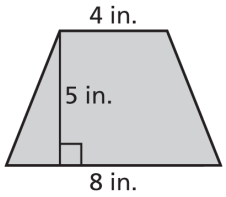

2.

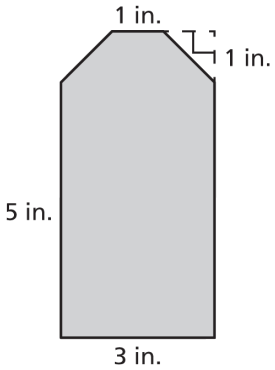

3.

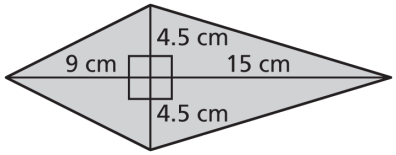

Find the area of the trapezoid.

4.

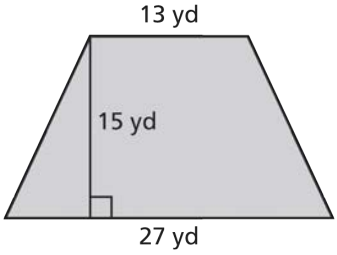

5.

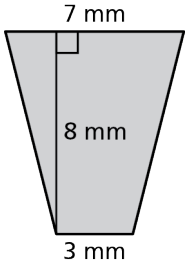

6.

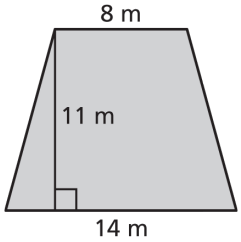

7.

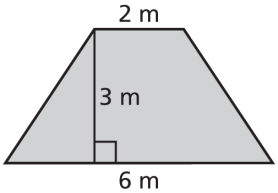

Your friend finds the area of the trapezoid. Is your friend correct? Explain your reasoning.

$$A = \frac{1}{2}(3)(2)(6) = 18 \text{ m}^2$$

Find the missing dimension of the trapezoid.

8.

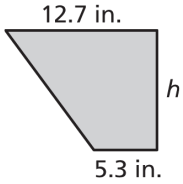

Area = 90 in.^{2}

9.

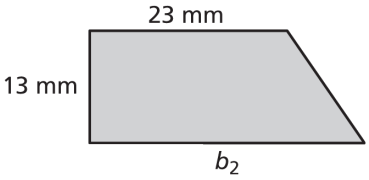

Area = 357.5 mm^2

10.

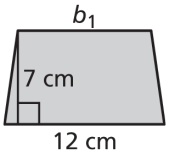

Area = 77 cm^2

Copyright © Big Ideas Learning, LLC
All rights reserved.